Name: _____ Date: _____

UNIT 7– TRIGONOMETRY REVIEW
MATH 3 HONORS

Part I Questions

1. Which of the following angles is coterminal with an angle of 130°, assuming both angles are drawn in the standard position?

   (1) 230° (3) 430°

   (2) -230° (4) -310°

   _____

2. If drawn in the standard position, which of the following angles terminates in the third quadrant?

   (1) 120° (3) -210°

   (2) -60° (4) 240°

   _____

3. A rotation angle, drawn in standard position, measures 1200°. In which quadrant does its terminal ray lie?

   (1) I (3) III

   (2) II (4) IV

   _____

4. Which of the following has the same reference angle as 150°?

   (1) 210° (3) 120°

   (2) 300° (4) 70°

   _____

5. The radian angle $\frac{3\pi}{4}$ is equivalent to

   (1) 67.5° (3) 270°

   (2) 135° (4) 325°

   _____

6. The angle 240° can be written equivalently as which of the following in the radian system?

(1) $\frac{7\pi}{6}$ (3) $\frac{3\pi}{2}$

(2) $\frac{5\pi}{4}$ (4) $\frac{4\pi}{3}$

_____

7. If the minute hand of a clock is 3.5 inches long and its tip rotates through a distance of 8 inches, then which of the following is closest to the angle that it rotates?

(1) 131° (3) 267°

(2) 174° (4) 314°

_____

8. A goat is attached to a 12 foot long leash pulled tight and rotates through an angle of 230°. Which of the following is closest to the distance that the goat travels?

(1) 23 ft (3) 41 ft

(2) 32 ft (4) 48 ft

_____

9. A point lies on the unit circle whose x-coordinate is $\frac{1}{4}$. If the point lies in the fourth quadrant, then which of the following is its y-coordinate?

(1) $\frac{3}{4}$ (3) $-\frac{\sqrt{7}}{4}$

(2) $-\frac{\sqrt{15}}{4}$ (4) $\frac{\sqrt{11}}{2}$

_____

10. The terminal ray of an angle drawn in standard position on the unit circle that measures 30° has coordinates of $\left(\frac{\sqrt{3}}{2}, \frac{1}{2}\right)$. Based on this information, what is the value of $\cos\left(150^\circ\right)$?

(1) $\frac{1}{2}$ (3) $\frac{\sqrt{3}}{2}$

(2) $-\frac{1}{2}$ (4) $-\frac{\sqrt{3}}{2}$

_____

11. For an angle A that terminates in the second quadrant, $\sin A = \frac{2}{3}$. Which of the following calculations would result in the value of $\cos A$?

(1) $\sqrt{1+\left(\frac{2}{3}\right)^2}$ (3) $-\sqrt{1-\left(\frac{2}{3}\right)^2}$

(2) $-\sqrt{1+\left(\frac{2}{3}\right)^2}$ (4) $\sqrt{1-\left(\frac{2}{3}\right)^2}$

_____

12. Which of the following could *not* be the value of the cosine of an angle?

(1) $-\frac{4}{5}$ (3) $\frac{\sqrt{11}}{4}$

(2) $\frac{7}{3}$ (4) $-\frac{\sqrt{3}}{2}$

_____

13. If α is an angle such that $0^\circ < \alpha < 90^\circ$ and $\sin\alpha = 0.56$ then which of the following is the value of $\sin\left(180^\circ - \alpha\right)$?

(1) 0.56 (3) 0.83

(2) −0.56 (4) −0.83

_____

14. If $f(x)=10\sin(2x)+8$ then $f\left(\frac{\pi}{4}\right)=$?

(1) $4\sqrt{2}$ (3) 18

(2) 8 (4) $28\sqrt{3}$

_____

15. If an angle has a positive cosine but a negative sine then it must terminate in which of the following quadrants?

(1) I (3) III

(2) II (4) IV

_____

16. Which of the following represents the range of the function $y=-6\sin(x)+10$?

(1) $-60 \le y \le 60$ (3) $-16 \le y \le 4$

(2) $0 \le y \le 20$ (4) $4 \le y \le 16$

_____

17.

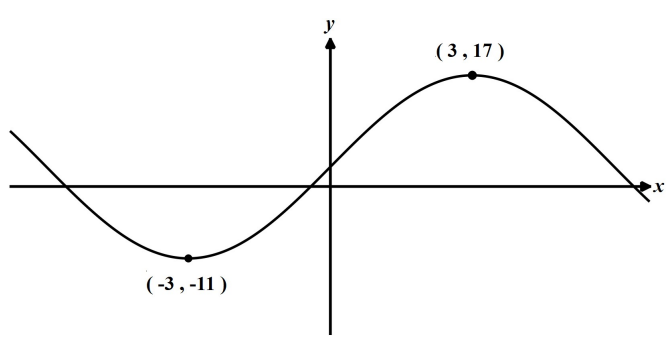

Given the sinusoidal graph with coordinates shown below, which of the following is the value of its amplitude?

(1) 14 (3) 12

(2) 6 (4) 28

_____

18. A periodic function has an equation $y=10\cos(8x)-2$. What is the horizontal distance between any two consecutive relative maximums on this graph?

(1) 10 (3) 8

(2) $\frac{\pi}{2}$ (4) $\frac{\pi}{4}$

_____

19.

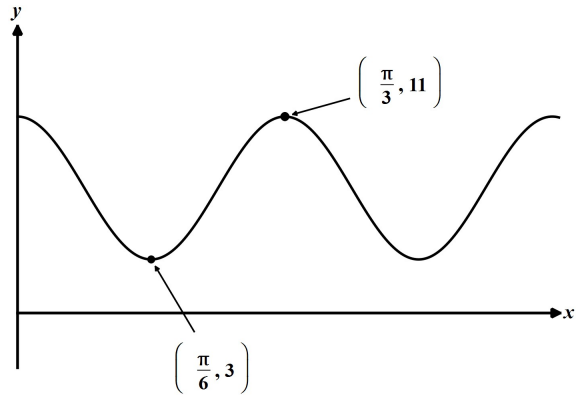

The graph shown below can be described using the equation $y = A\cos(Bx) + k$. Which of the following is the value of $B + k$?

(1) 5π

(2) 13

(3) 11

(4) $\frac{\pi}{7}$

_____

20. Which of the following lines would the graph of $y = -5\sin(x) + 14$ *not* intersect?

(1) $x = 0$

(2) $x = \pi$

(3) $y = 20$

(4) $y = 9$

_____

21. A person riding a Ferris wheel at a local fair makes one complete trip around in 10 minutes. Their height can be modeled using a sine function of the form $y = A\sin(Bt) + C$, where t is the amount of time the person has been traveling, in minutes. Which of the following must be the value of B?

(1) 10

(2) $\frac{1}{20}$

(3) 10π

(4) $\frac{\pi}{5}$

_____

22. The volume of water in a tank varies periodically. At $t = 0$ it is at its maximum of 650 gallons and at $t = 5$ it is at its minimum of 120 gallons. Which of the following functions would best model the volume of water in this tank as a function of time in hours?

(1) $V = 265\cos\left(\frac{2\pi}{10}t\right) + 385$

(2) $V = -770\sin(10t) + 385$

(3) $V = -385\cos(5t) + 265$

(4) $V = 265\sin\left(\frac{\pi}{10}t\right) + 770$

_____

23. The terminal ray of an angle drawn in standard position passes through the point $(.508,.862)$ on the unit circle. Which of the following is closest to the tangent of this angle?

(1) .685 (3) 1.697

(2) 1.291 (4) 2.883

_____

24. If α is an angle drawn in the standard position with its terminal ray landing in the fourth quadrant and $\csc(\alpha) = -5$, then which of the following is the exact value of $\cos(\alpha)$?

(1) $-\frac{1}{5}$ (3) $\frac{\sqrt{24}}{5}$

(2) $-\frac{24}{25}$ (4) $\frac{\sqrt{6}}{2}$

_____

25. For the angle θ it's known that $\cot(\theta) < 0$ and $\sin(\theta) > 0$. In which quadrant does the terminal ray of θ lie?

(1) I (3) III

(2) II (4) IV

_____

Free Response Questions

26. An angle drawn in standard position measures 10 radians. In what quadrant does its terminal ray lie? Show the reasoning that leads to your answer.

27.

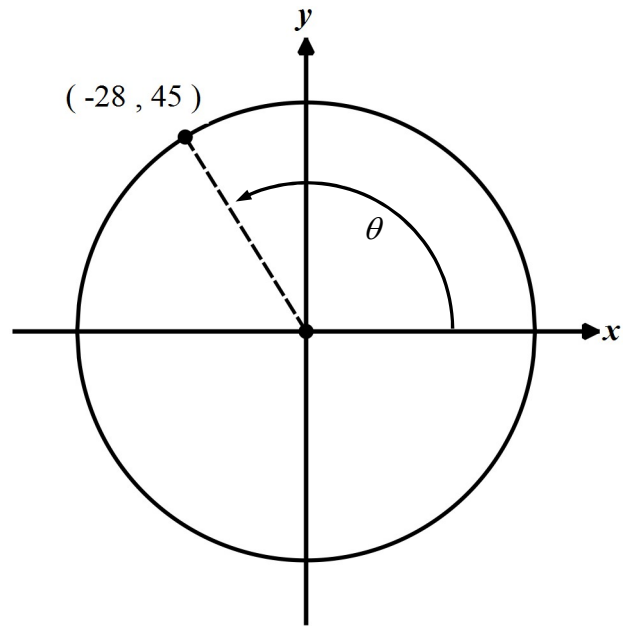

Given the following circle (note that it is **not** the **unit circle**) with the angle θ marked, state the values of each of the following:

(a) The radius of the circle

(b) $\sin\theta =$

(c) $\cos\theta =$

(d) $\tan\theta =$

(e) $\sec\theta =$

(f) $\csc\theta =$

(g) $\cot\theta =$

28.

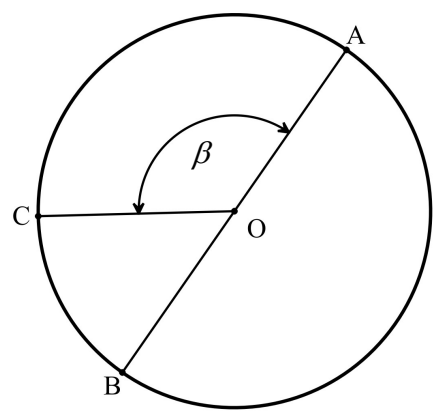

In the circle shown below, $AB = 30$ and the length of the minor arc from point A to point C is 40. Find the exact measure of the marked angle β in terms of radians. Show how you arrived at your answer.

29. For an angle A it is known that $\sin A = \frac{3}{4}$ and $\cos A < 0$. Determine the value of $\tan A$. Show how you arrived at your answer.

30.

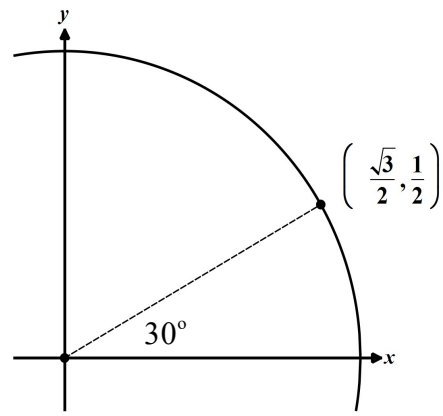

A portion of the unit circle is shown below. Based on this information, determine the value of $\sec(150^\circ)$ in exact form. Explain how you arrived at your answer.

31. For the function $f(x) = 6\sin(10x) + 8$, explain why the equation $f(x) = 0$ would fail to have any solutions.

32. For the function $f(x) = A\sin\left(\frac{\pi}{5}x\right) + k$, it is known that $f(3) = 7$. Explain why $f(13)$ must also equal 7.

33.

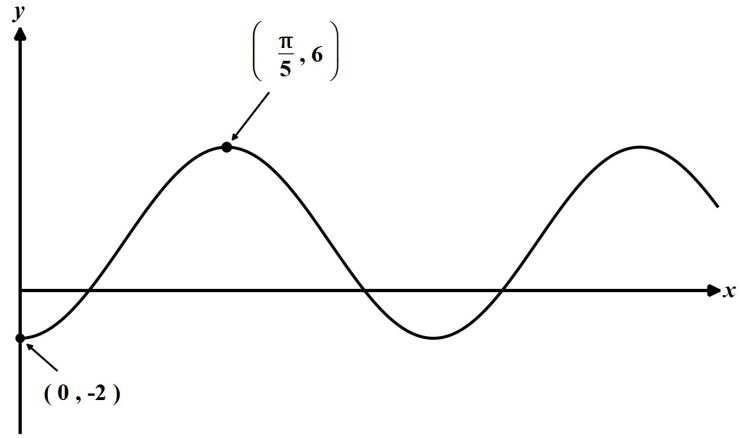

The graph shown below can be modeled using the equation $y = A\cos(Bx) + C$. Determine the values of A, B, and C. Show how you arrived at your results.

34.

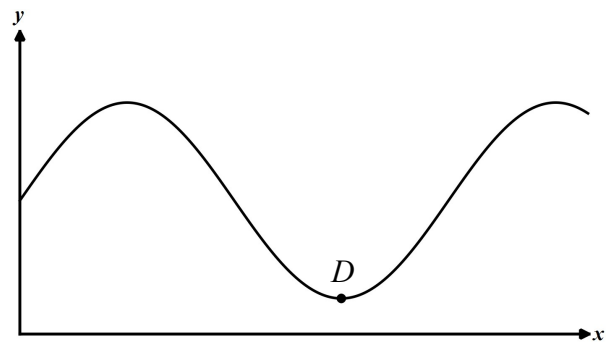

If the function $y = A\sin\left(\frac{\pi}{8}x\right) + C$ is graphed below, answer the following questions about point D marked.

(a) What is the numerical value of the x-coordinate of point D? Show how you arrived at your answer.

(b) What is the y-coordinate of D in terms of the constants A and C?

35. A person's height, in feet above the ground, on a Ferris wheel can be modeled using the equation $h(t) = -45\cos\left(\frac{\pi t}{7}\right) + 52$, where t is the time the rider has been on the wheel in minutes. What is the maximum height the rider reaches and the time it takes to first reach this height if they get on at $t = 0$. Explain how you arrived at your answer.